Unit 3: Our Green Friends

1. Name the type of each plant.

a.

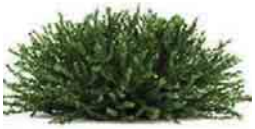

b.

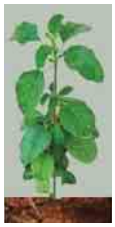

c.

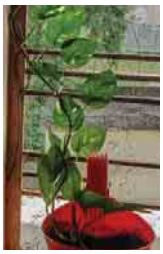

d.

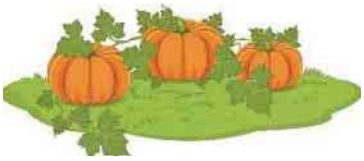

e.

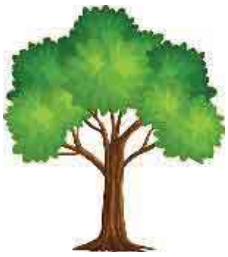

2.

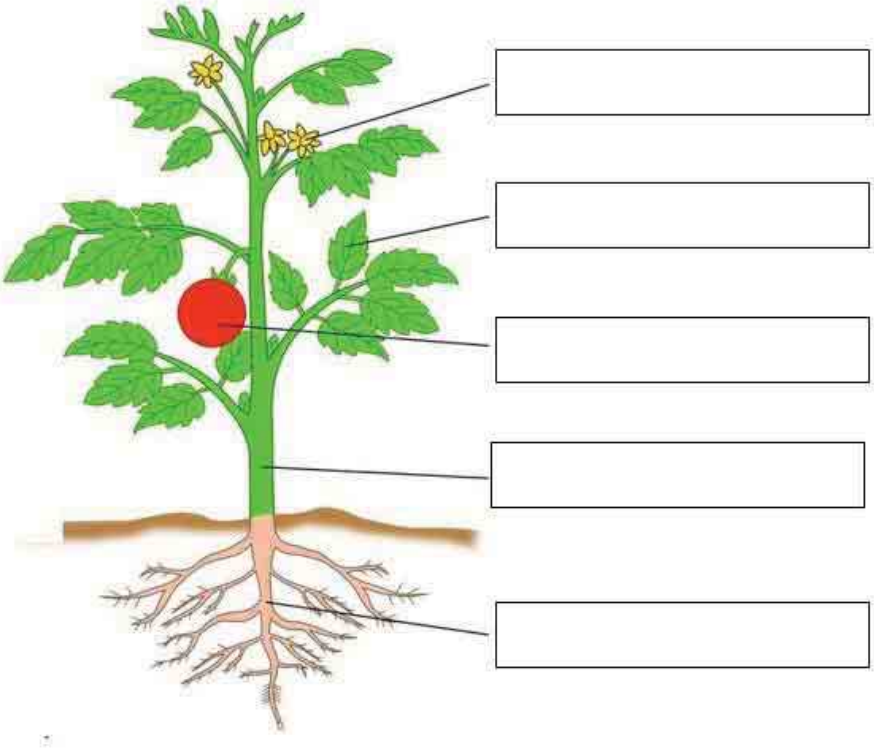

Label the parts of the plant.

Parts of a Plant

3. Give 2 examples of trees and 2 examples of climbers.

Trees: _____

Climbers: _____

4. How are trees different from climbers? To answer, complete the following table.

	Trees	**Climbers**
Size		
Stem		
Can they stand erect without support?		

5. Match the parts of a plant with their functions.

No.	**Part of a Plant**	**Function**
1.	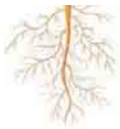 Roots	Protect the seeds
2.	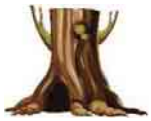 Stem	Take water and nutrients from the soil
3.	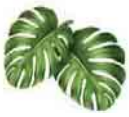 Leaves	Take food and water to all parts of the plant
4.	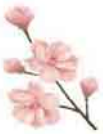 Flowers	Give rise to new plants
5.	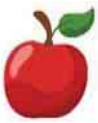 Fruits	Produce seeds

6.	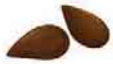 Seeds	Make food for the plant

6. A seed grows into a plant through the different stages shown below. Number these stages correctly.

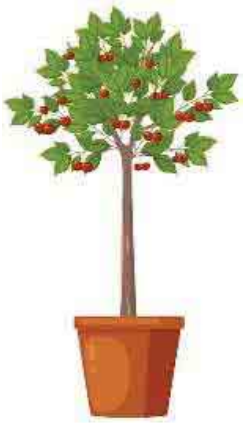	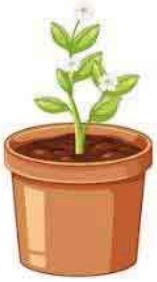	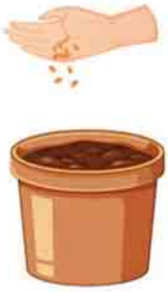	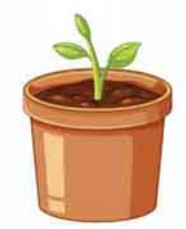

7. Fill in the blanks with the help of the pictures.

Plants need 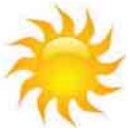 _____, 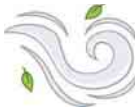 _____, 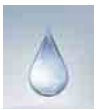

_____ , and good 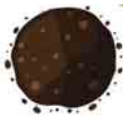 _____ to grow.

Green 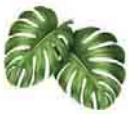 _____ of plants prepare food.

8. Write True or False.

a. Wood is used to make furniture. _____

b. Plants do not give shelter to animals. _____

c. Plants give us oxygen to breathe. _____

9. Match each item with the thing used to make it.

Item	Thing used to make the item
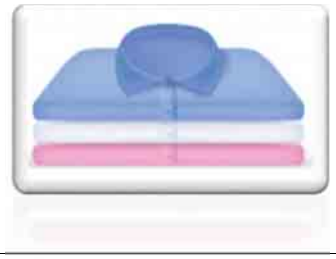	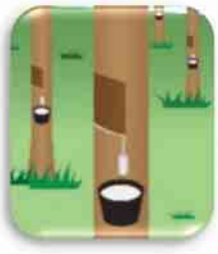
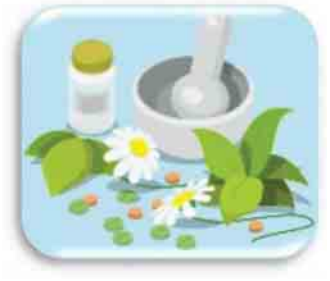	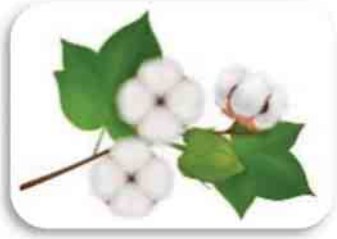
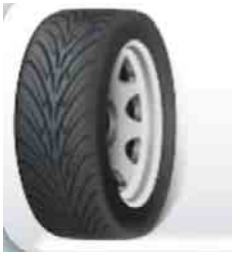	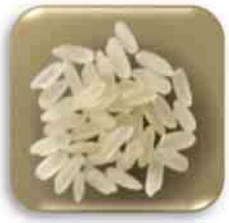
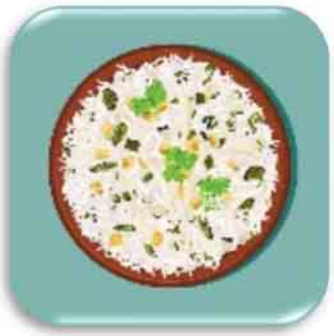	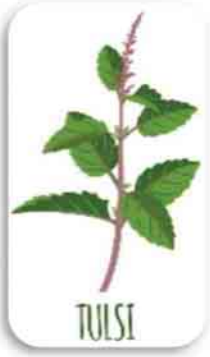

10. Write any 2 ways in which you will take care of plants.

_____

_____

_____

11. Draw a plant with flowers and fruits and colour it beautifully.